Apple Orchard Ten Frames

Count the apples in each ten-frame. Write the number.

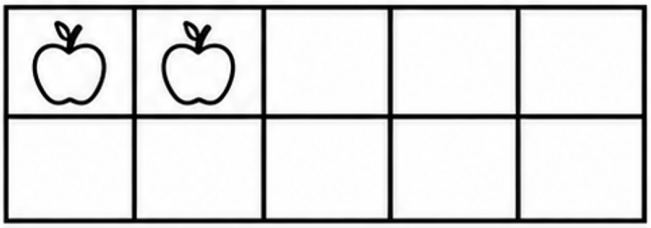

How many apples?

_____

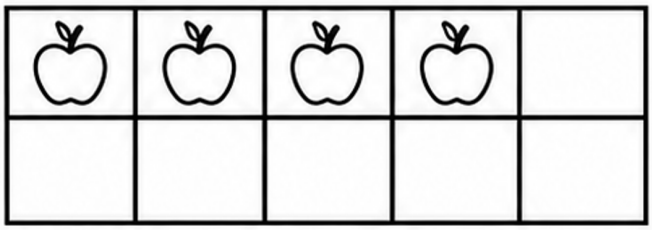

How many apples?

_____

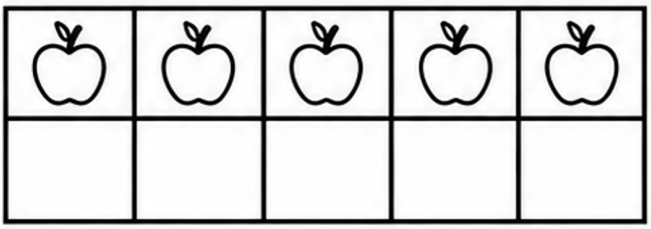

How many apples?

_____

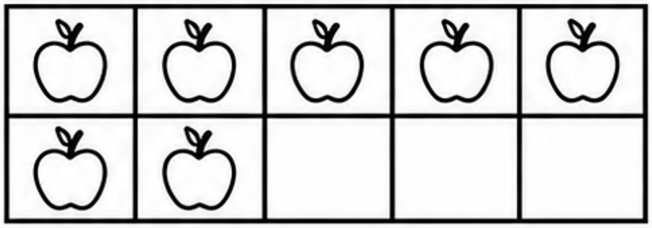

How many apples?

_____

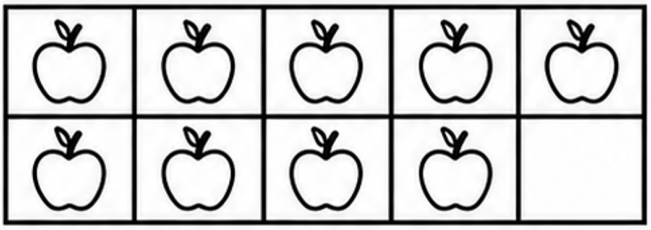

How many apples?

_____

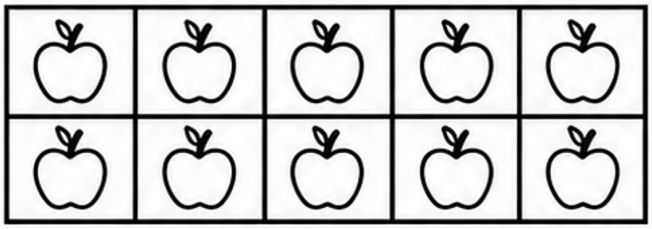

How many apples?

_____

CheeryPages.com