Bakery Count and Circle

Count the treats in each row. Circle the correct number.

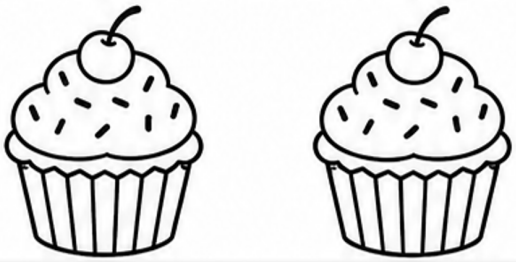	1 2 3
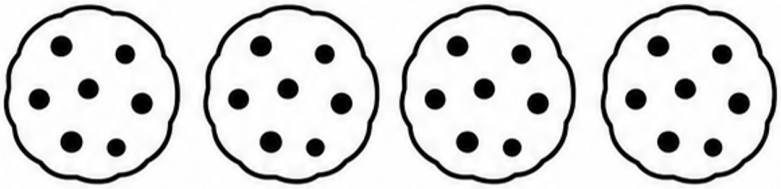	3 4 5
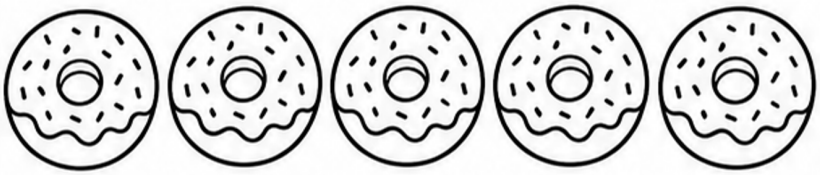	4 5 6
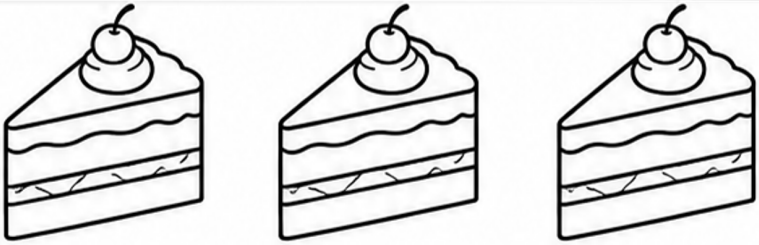	2 3 4
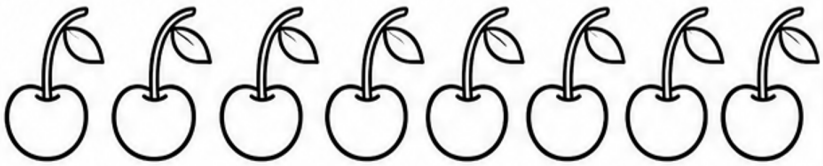	6 7 8
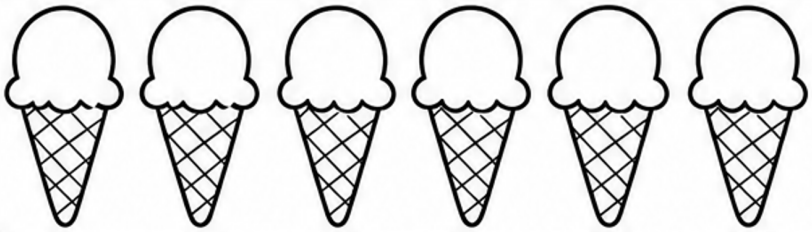	5 6 7

CheeryPages.com