Beehive Ten Frames

Count the bees in each ten-frame. Write the number.

How many bees? 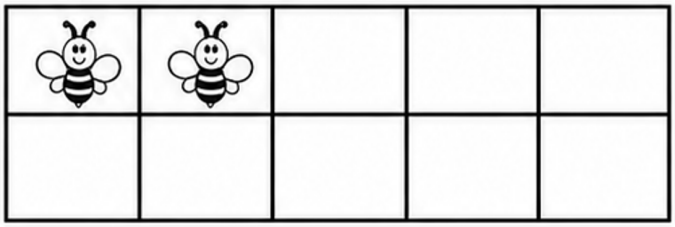 _____

How many bees? 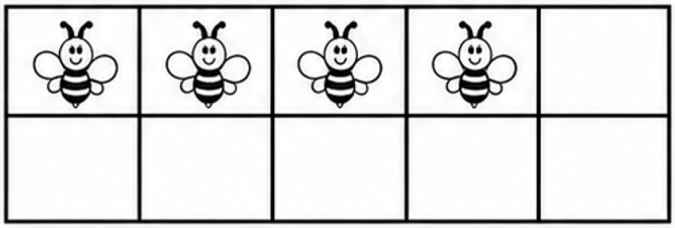 _____

How many bees? 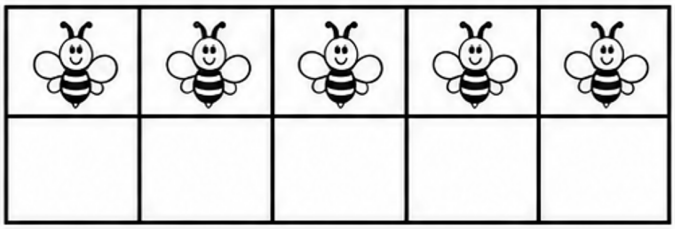 _____

How many bees? 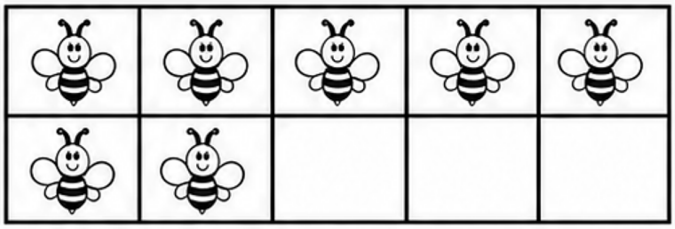 _____

How many bees? 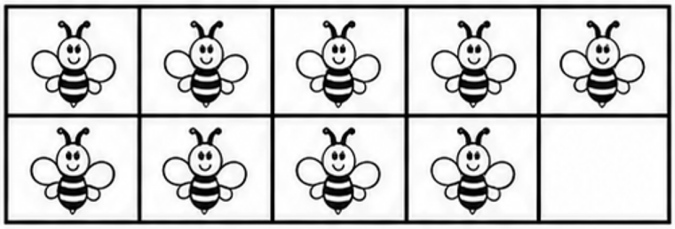 _____

How many bees? 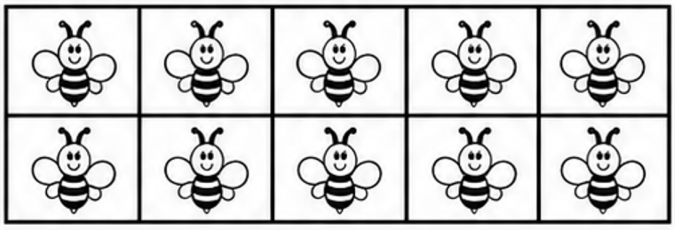 _____

CheeryPages.com