Farm Chick Ten Frames

Count the chicks in each ten-frame. Write the number.

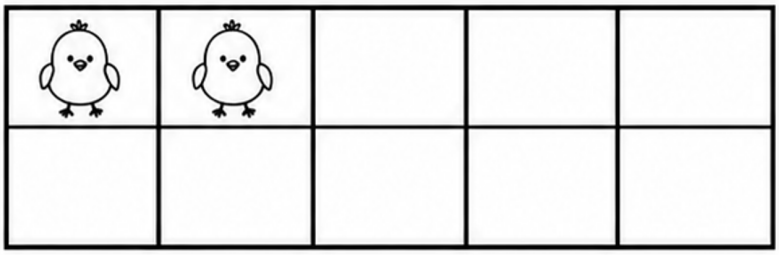

How many chicks?

_____

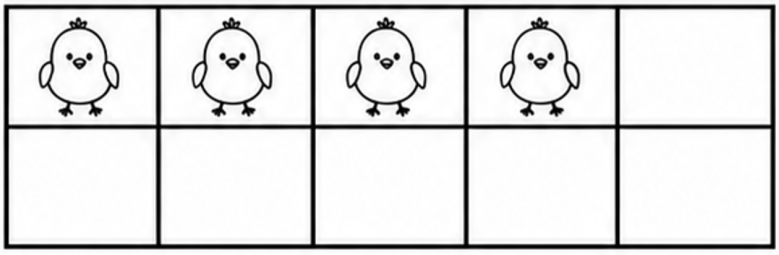

How many chicks?

_____

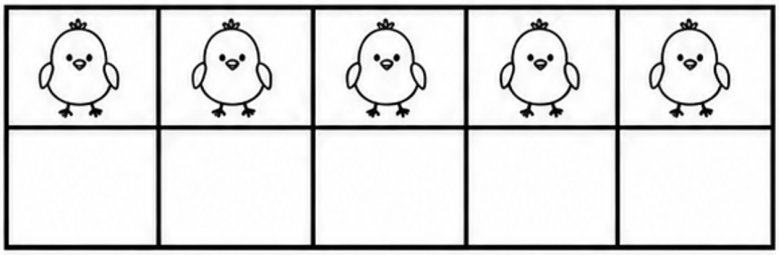

How many chicks?

_____

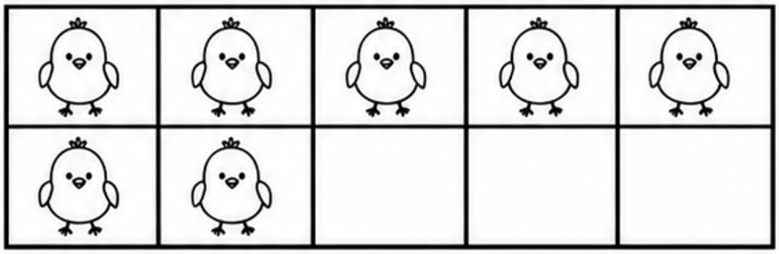

How many chicks?

_____

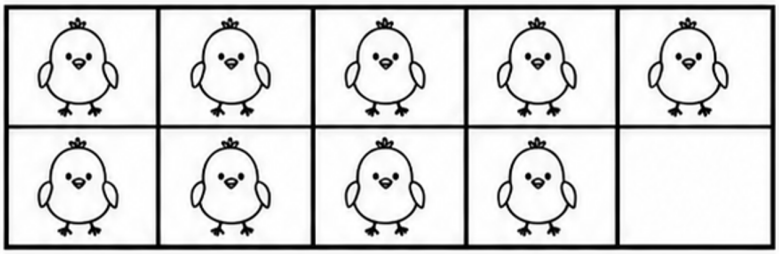

How many chicks?

_____

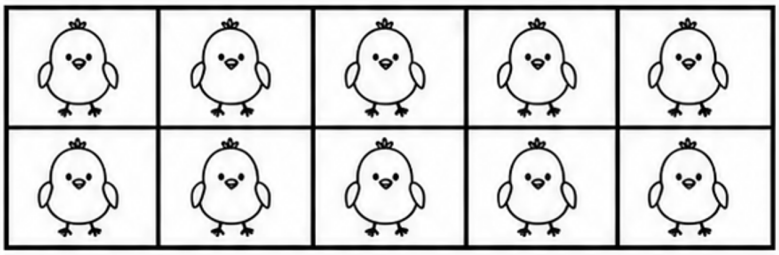

How many chicks?

_____

CheeryPages.com