Construction Count and Match

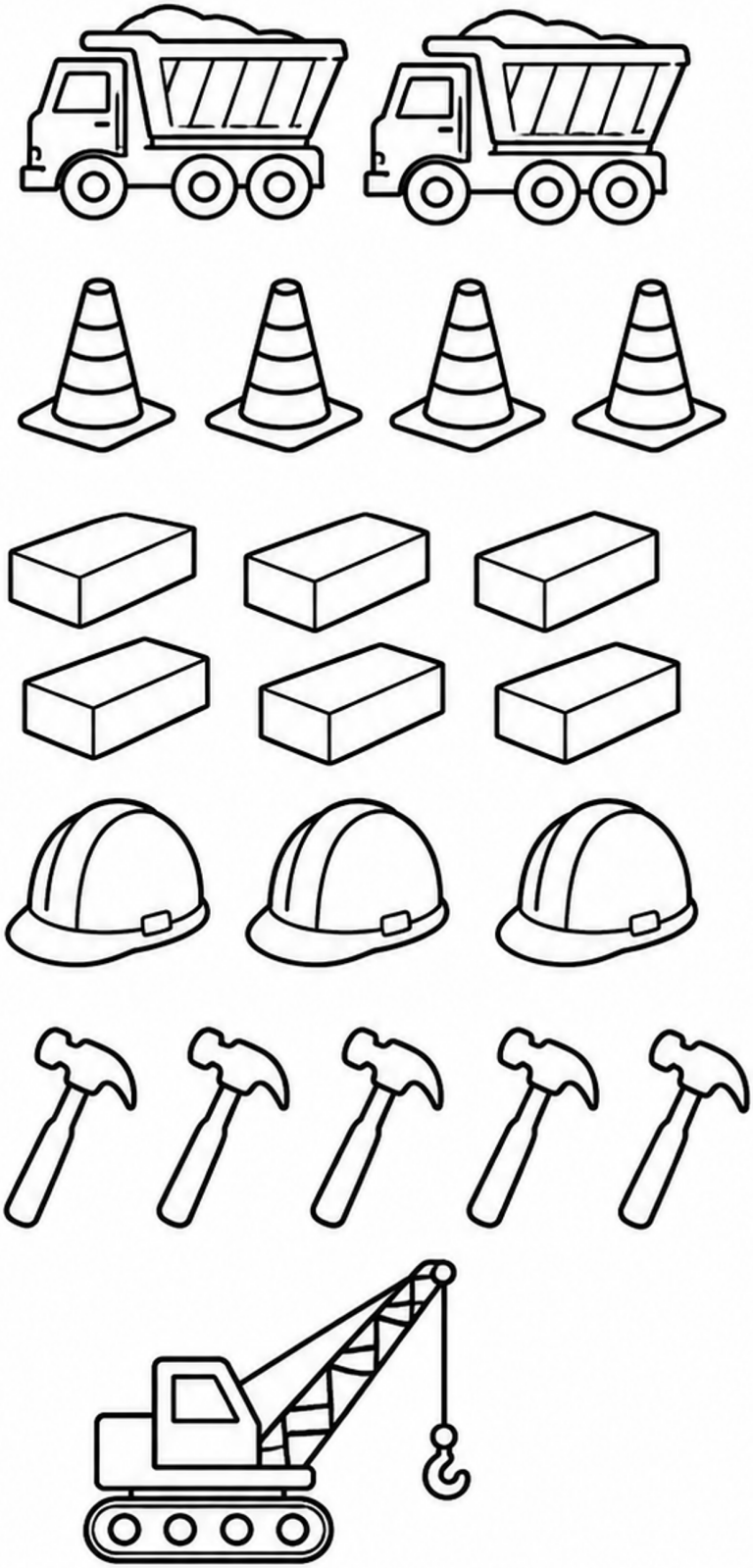

Count each group. Draw a line to the matching number.

6

1

4

5

2

3

CheeryPages.com