Dinosaur Egg Ten Frames

Count the dinosaur eggs in each ten-frame. Write the number.

How many eggs? 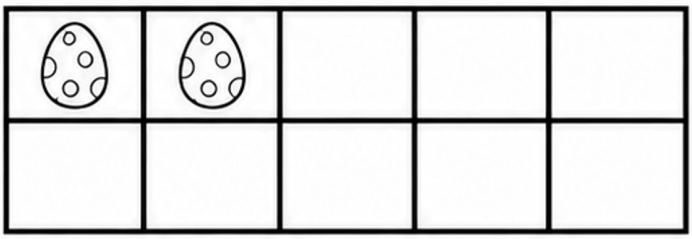 _____

How many eggs? 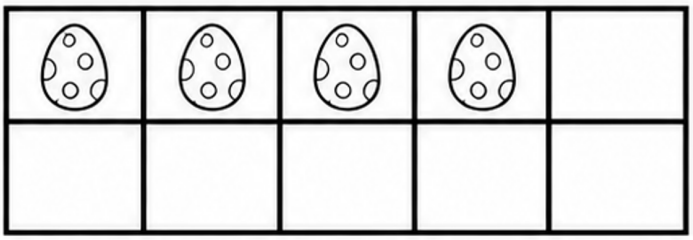 _____

How many eggs? 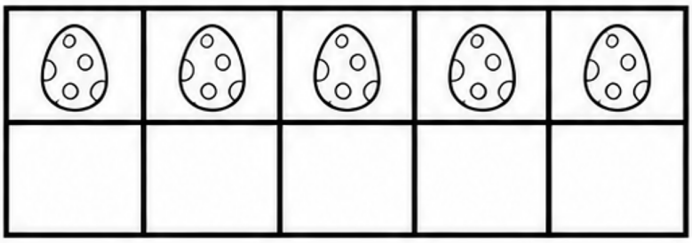 _____

How many eggs? 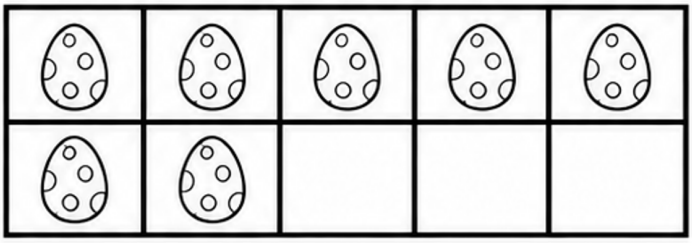 _____

How many eggs? 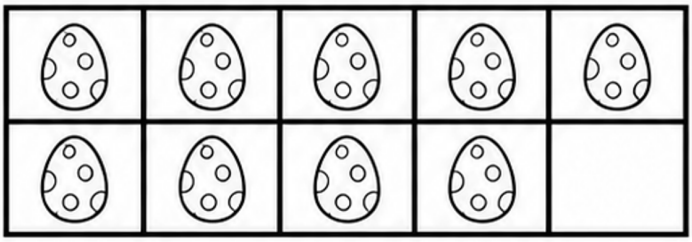 _____

How many eggs? 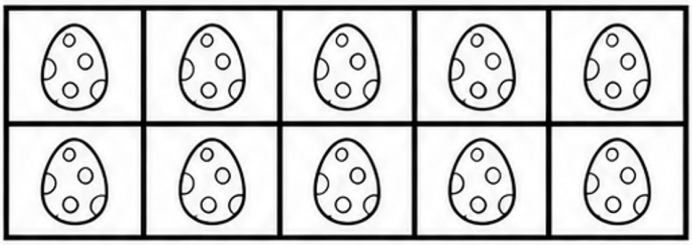 _____

CheeryPages.com