Dino Egg Counting

Count each group. Circle the correct number.

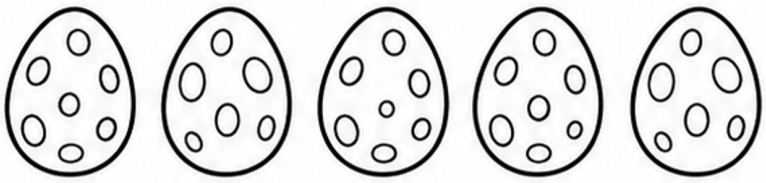	5	2	6
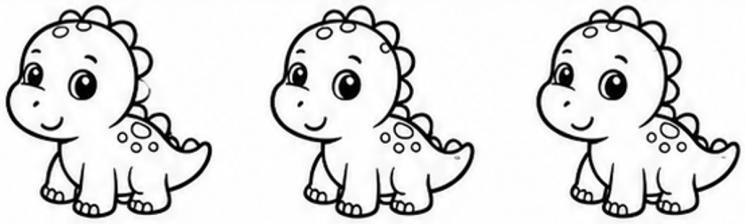	4	1	3
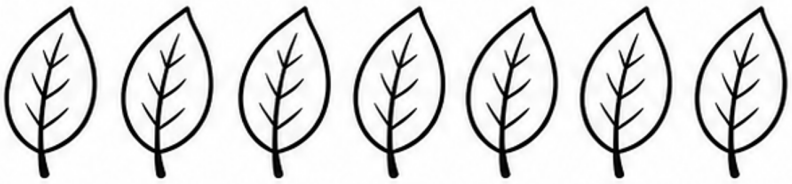	7	5	8
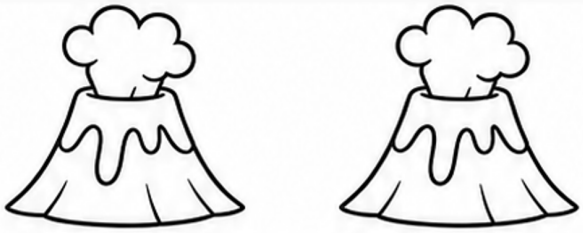	2	3	4
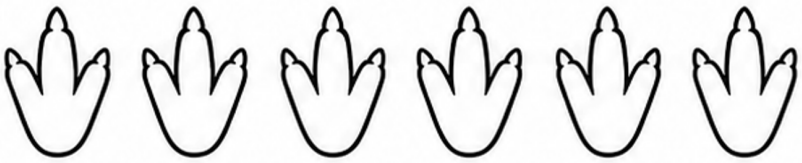	8	6	7
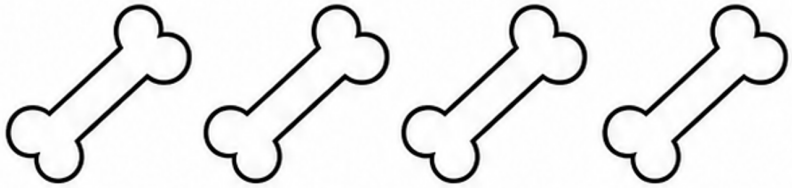	4	5	2

CheeryPages.com