Dinosaur Count and Discover

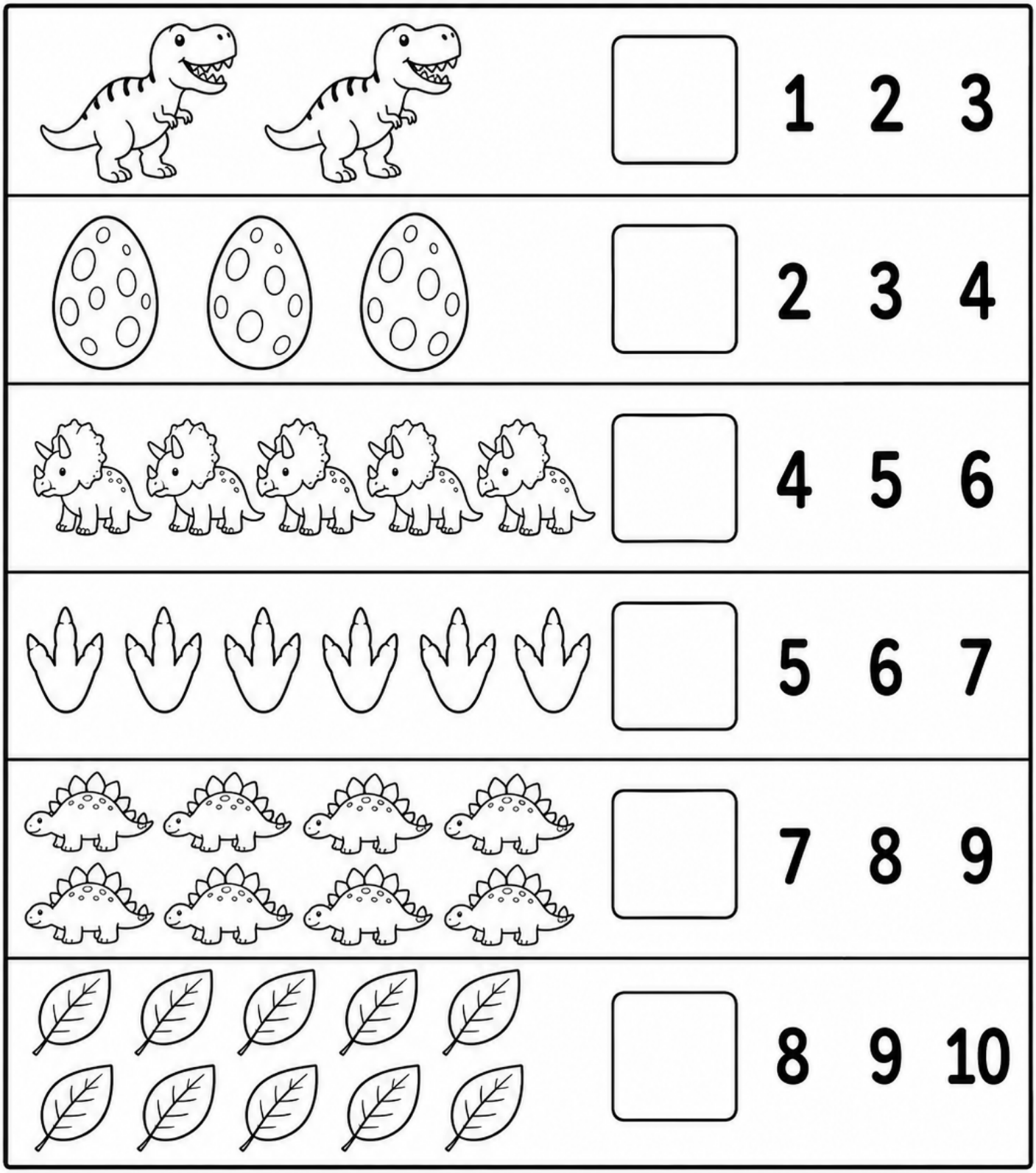

Count each dinosaur group. Write the number in the box.
Then circle the correct answer.

CheeryPages.com