Farmyard Counting Fun

Count each farm group. Write the number in the box.
Then circle the correct answer.

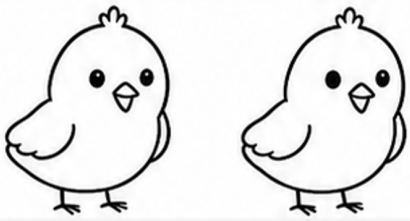

1 2 3

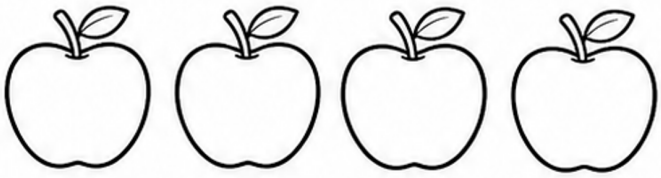

3 4 5

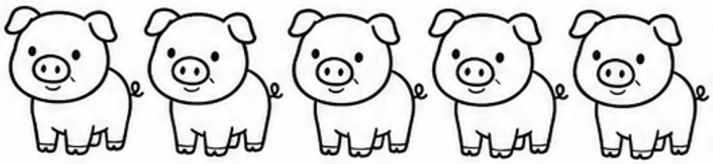

4 5 6

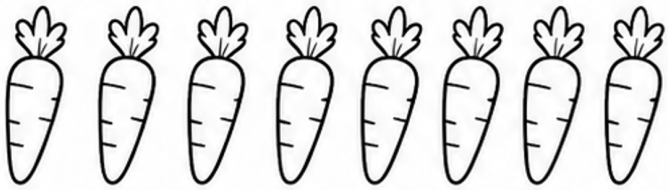

6 7 8

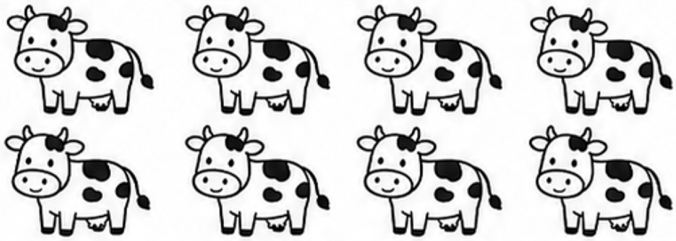

7 8 9

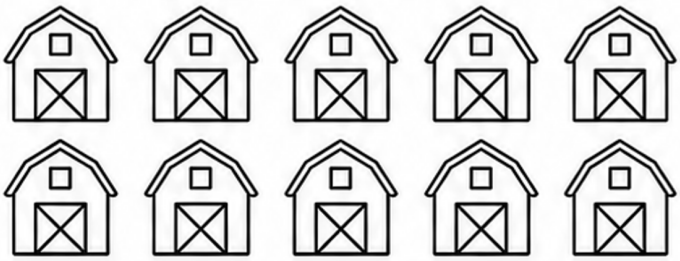

8 9 10

CheeryPages.com