Ocean Fish Ten Frames

Count the fish in each ten-frame. Write the number.

How many fish? 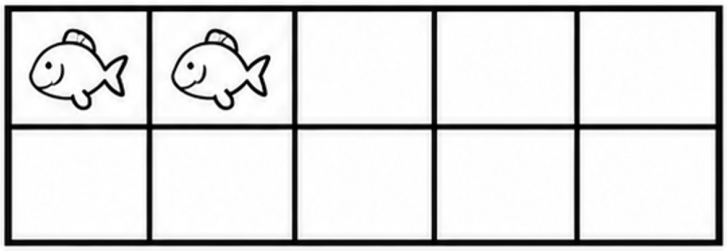

How many fish? 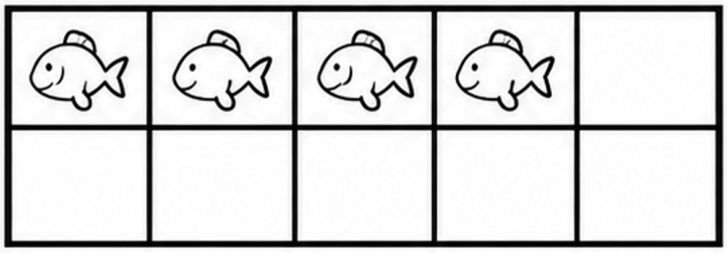

How many fish? 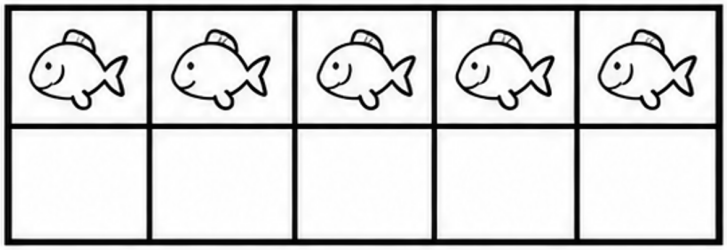

How many fish? 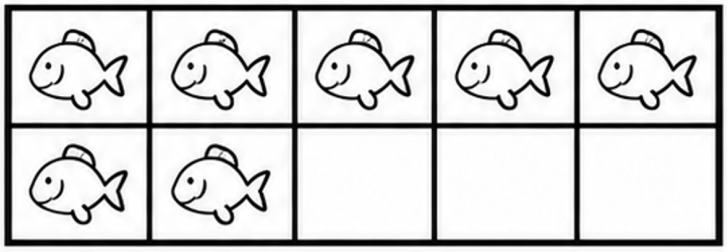

How many fish? 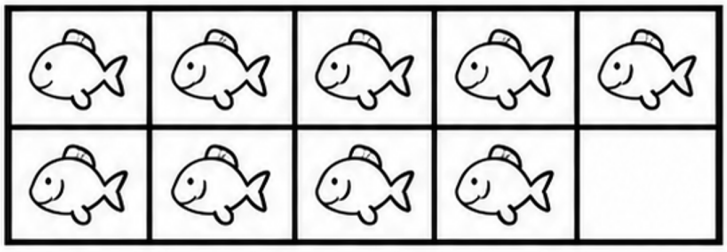

How many fish? 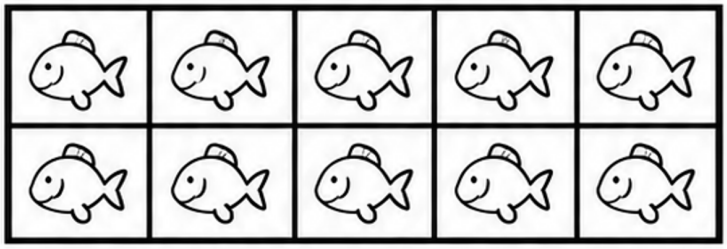

CheeryPages.com