Flower Garden Ten Frames

Count the flowers in each ten-frame. Write the number.

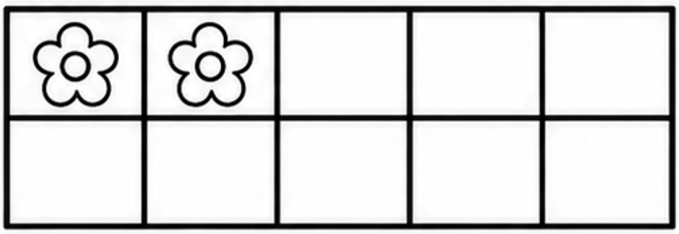

How many flowers?

_____

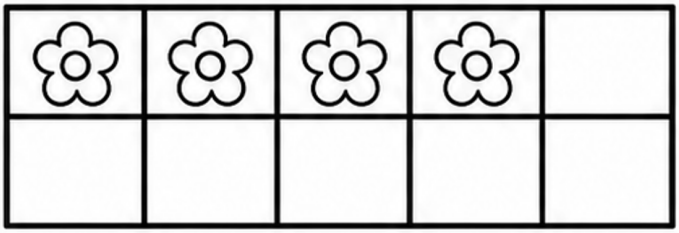

How many flowers?

_____

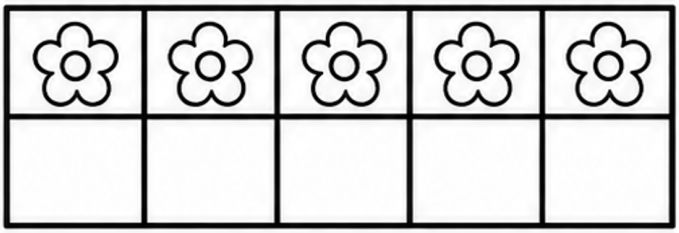

How many flowers?

_____

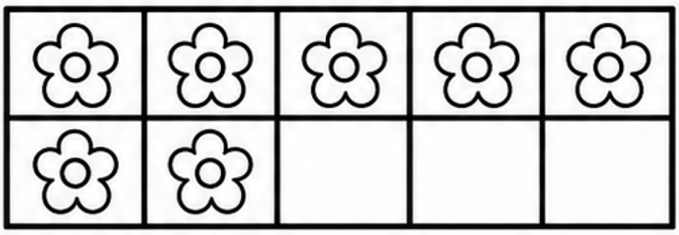

How many flowers?

_____

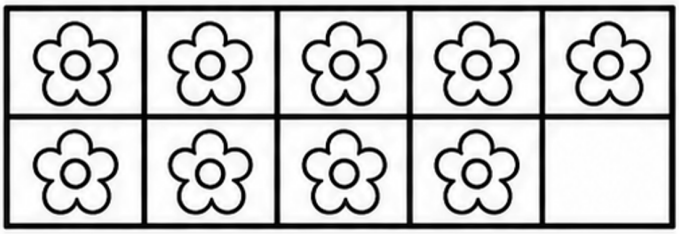

How many flowers?

_____

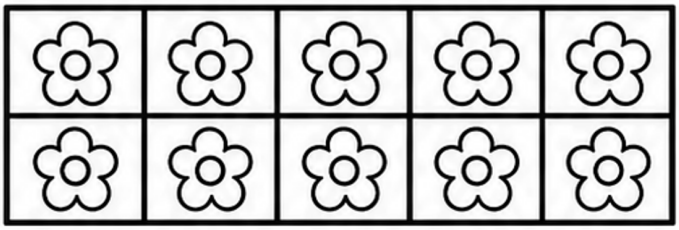

How many flowers?

_____

CheeryPages.com