Ladybug Garden Ten Frames

Count the ladybugs in each ten-frame. Write the number.

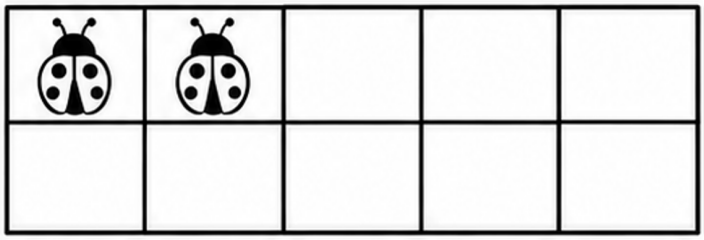

How many ladybugs?

_____

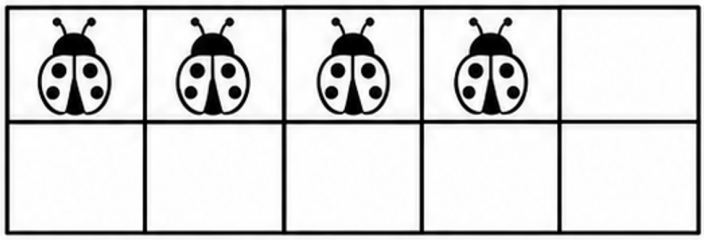

How many ladybugs?

_____

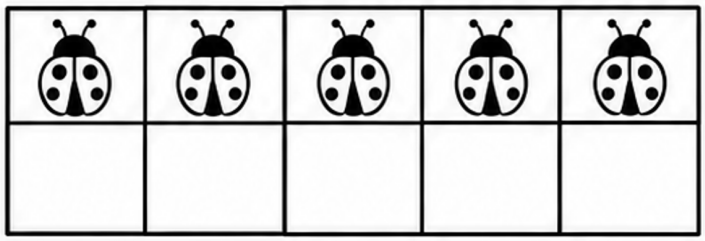

How many ladybugs?

_____

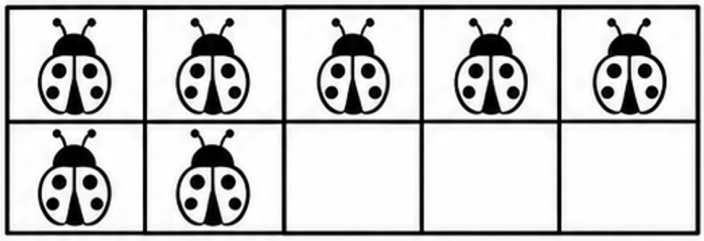

How many ladybugs?

_____

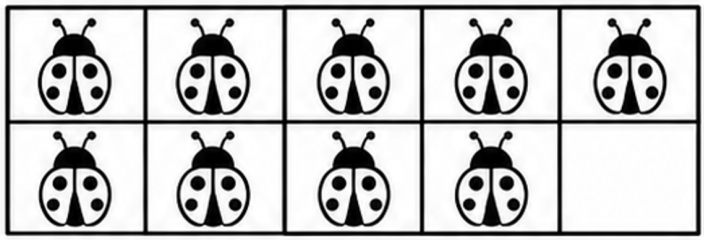

How many ladybugs?

_____

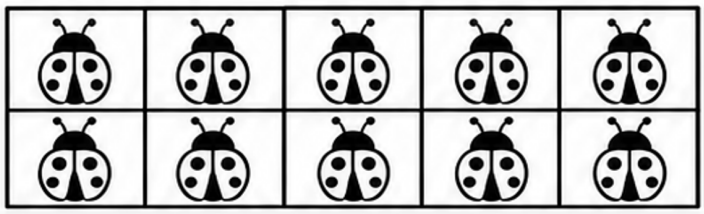

How many ladybugs?

_____

CheeryPages.com