Pumpkin Patch Ten Frames

Count the pumpkins in each ten-frame. Write the number.

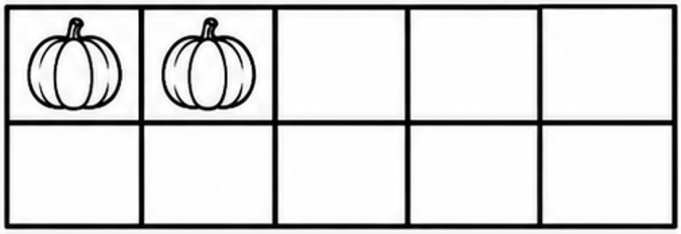

How many pumpkins?

_____

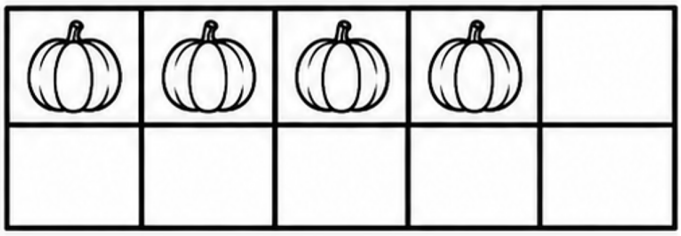

How many pumpkins?

_____

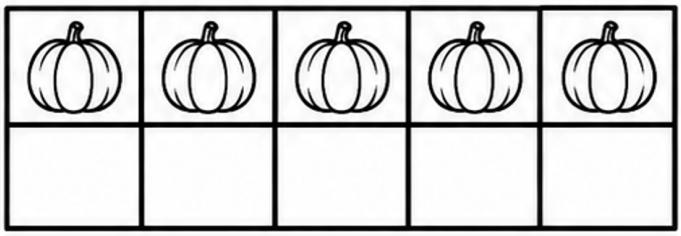

How many pumpkins?

_____

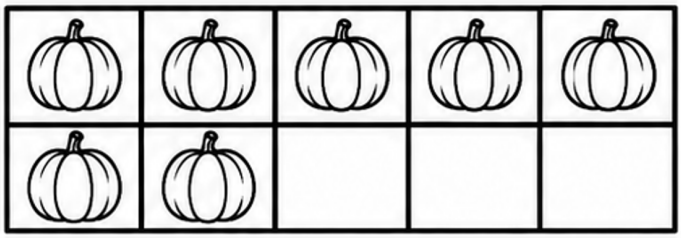

How many pumpkins?

_____

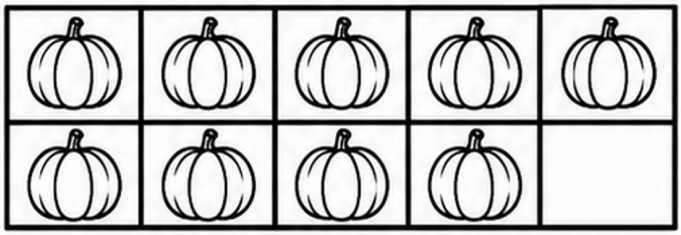

How many pumpkins?

_____

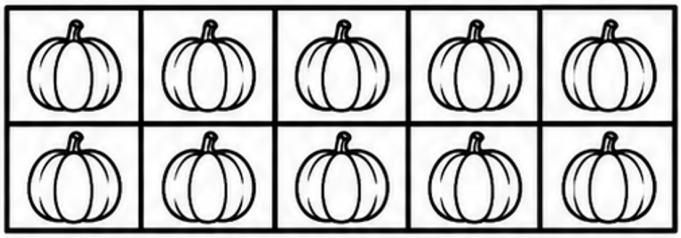

How many pumpkins?

_____

CheeryPages.com