School Time Counting

Count each group. Circle the correct number.

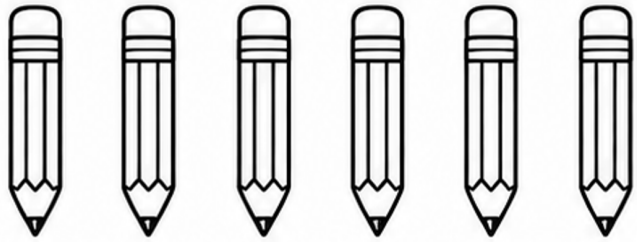	4	6	7
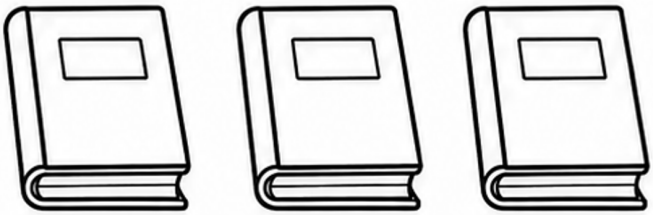	3	5	2
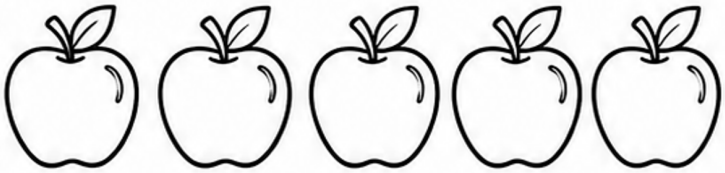	1	5	6
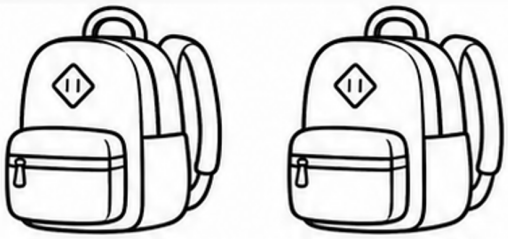	4	2	3
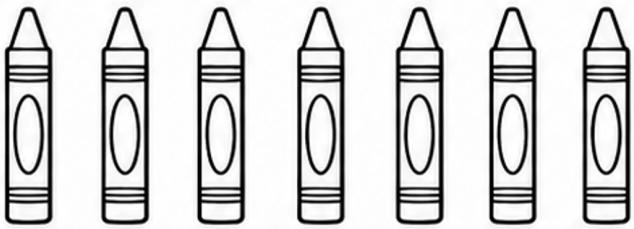	6	8	7
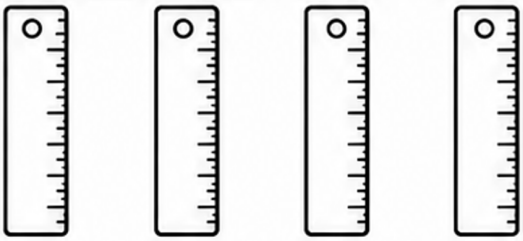	4	1	5

CheeryPages.com