Shape Count and Circle

Count the shapes in each row. Circle the correct number.

△ △ △ △	3 4 5
♡ ♡ ♡ ♡ ♡	4 6 5
☆ ☆ ☆ ☆ ☆ ☆ ☆	6 7 8
○ ○ ○	2 3 4
□ □ □ □ □ □ □ □	8 7 9
▯ ▯ ▯ ▯ ▯ ▯	5 6 7

CheeryPages.com