Shape Count and Circle

Count the shapes in each row. Circle the correct number.

○ ○ ○	2 3 4
♡ ♡ ♡ ♡ ♡	4 5 6
☆ ☆ ☆ ☆ ☆ ☆	5 6 7
□ □ □ □	3 4 5
△ △ △ △ △ △ △	6 7 8
▯ ▯ ▯ ▯ ▯ ▯ ▯ ▯	7 8 9

CheeryPages.com