Space Star Ten Frames

Count the stars in each ten-frame. Write the number.

How many stars? 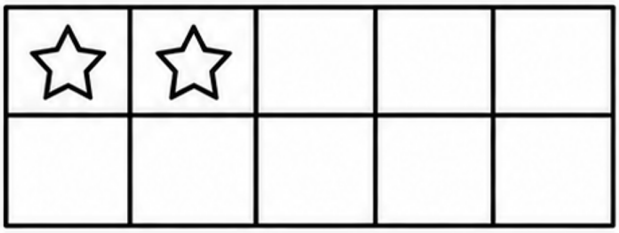 _____

How many stars? 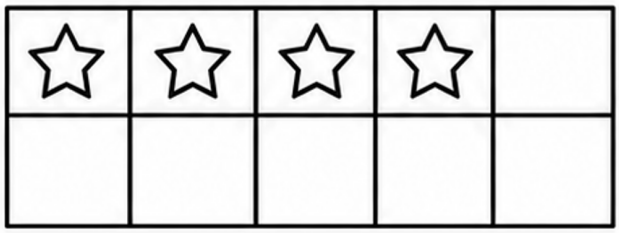 _____

How many stars? 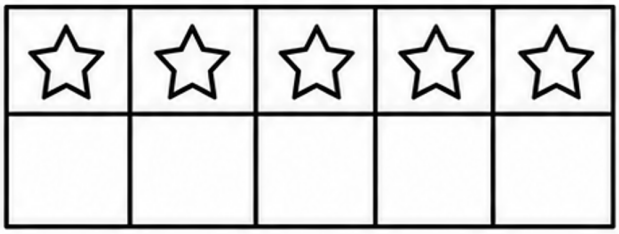 _____

How many stars? 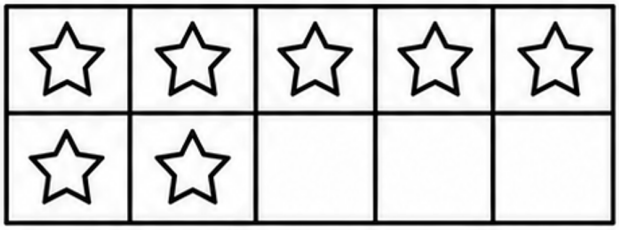 _____

How many stars? 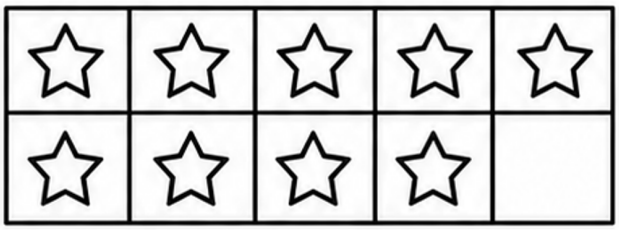 _____

How many stars? 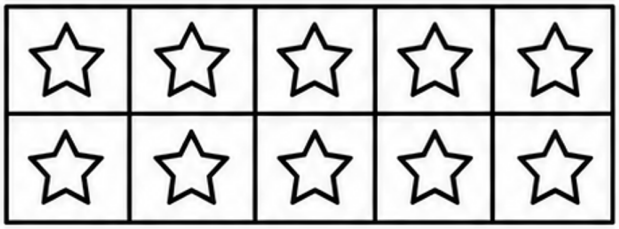 _____

CheeryPages.com