Sweet Shop Counting

Count the treats. Circle the correct number.

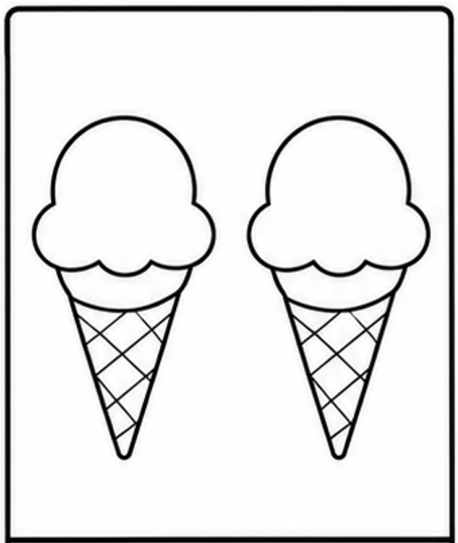

2 5 4

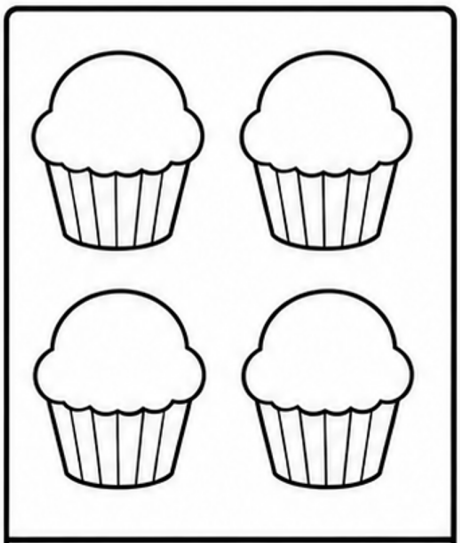

1 4 6

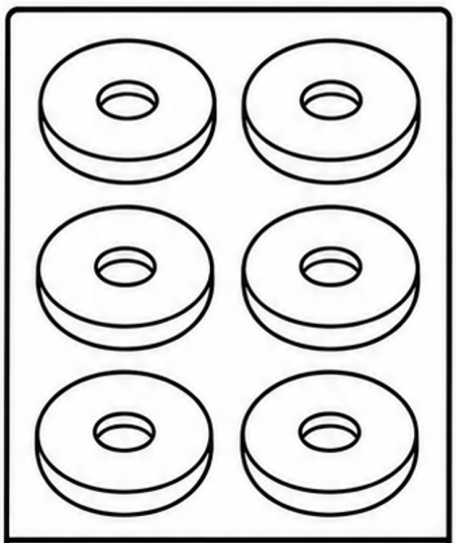

6 8 3

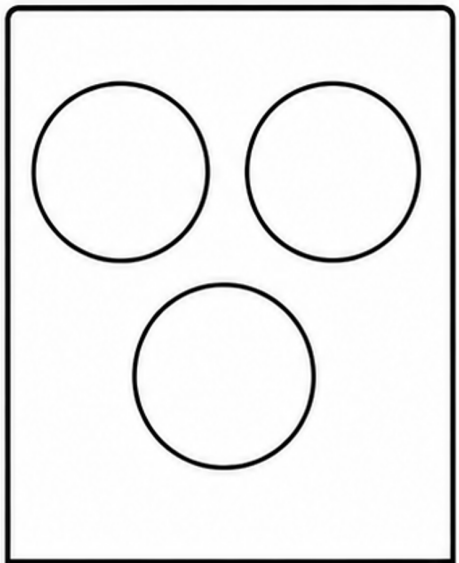

5 3 2

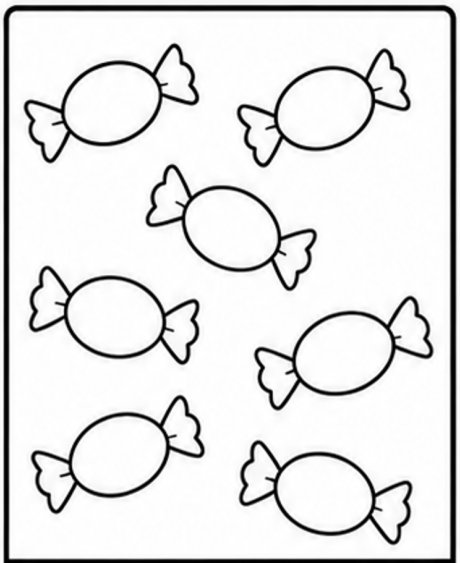

7 9 4

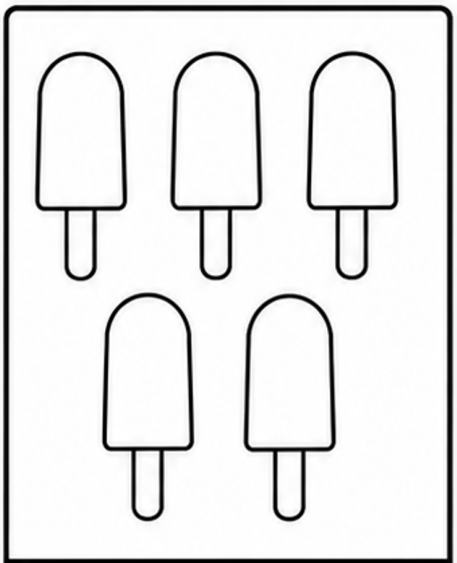

8 5 6

CheeryPages.com