# Construction Counting Crew

Count each construction group. Write the number in the box. Then circle the correct answer.

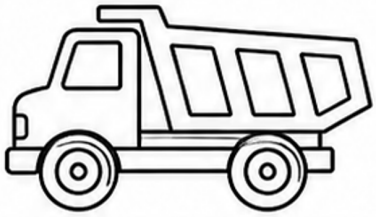

1 2 3

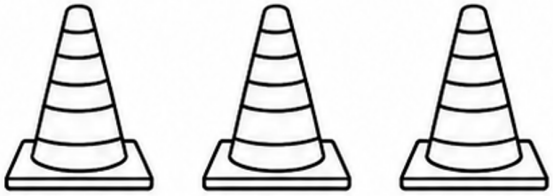

2 3 4

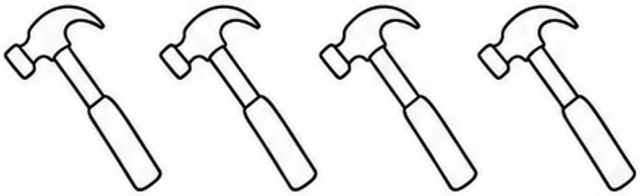

3 4 5

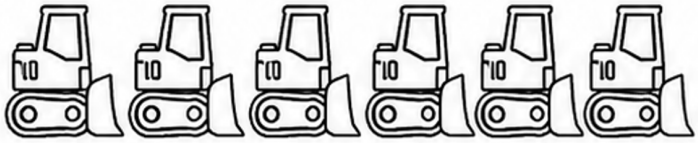

5 6 7

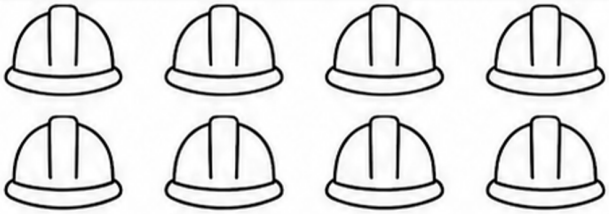

7 8 9

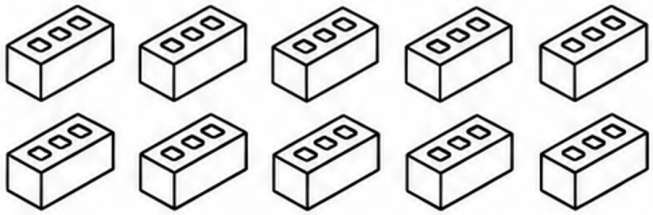

8 9 10

CheeryPages.com